NUMERI ORDINALI

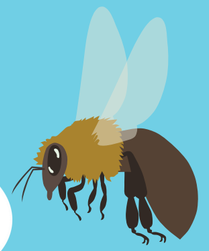
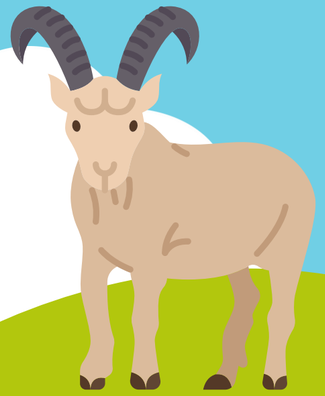
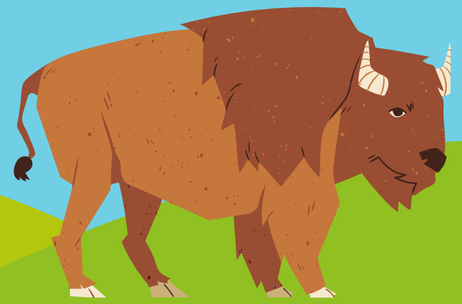
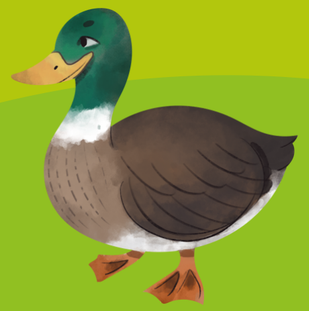
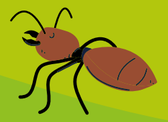
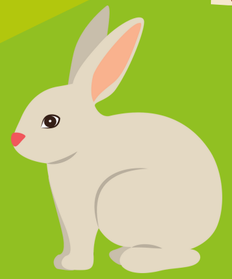
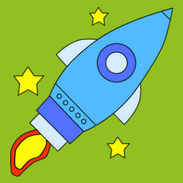

NUMERI ORDINALI

PRIMO 1

SECONDO 2

TERZO 3

QUARTO 4

QUINTO 5

SESTO 6

SETTIMO 7

OTTAVO 8

NONO 9

DECIMO 10

NUMERI ORDINALI

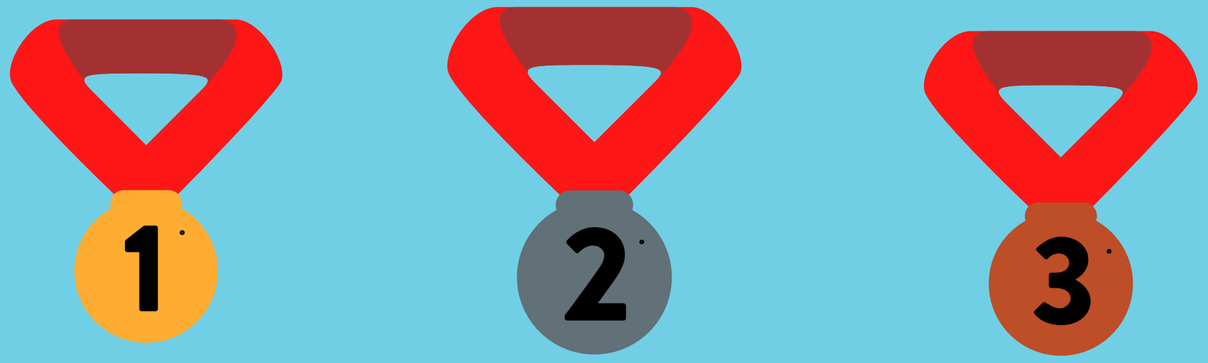

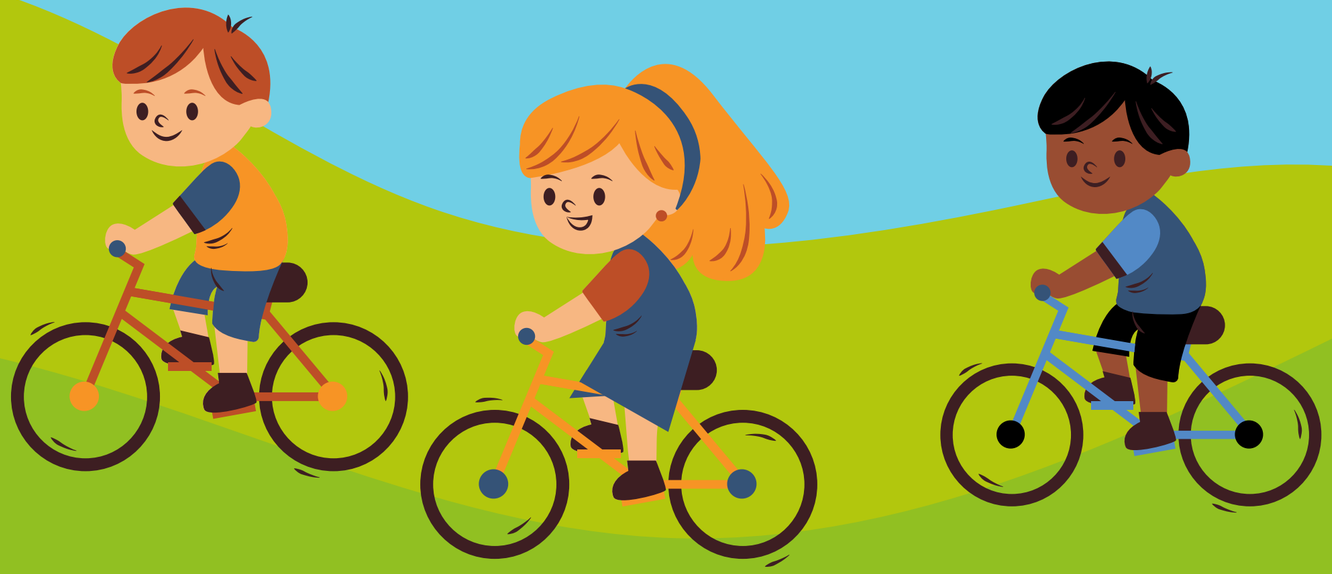

IN QUALE POSIZIONE SI TROVA LA PAPERA?

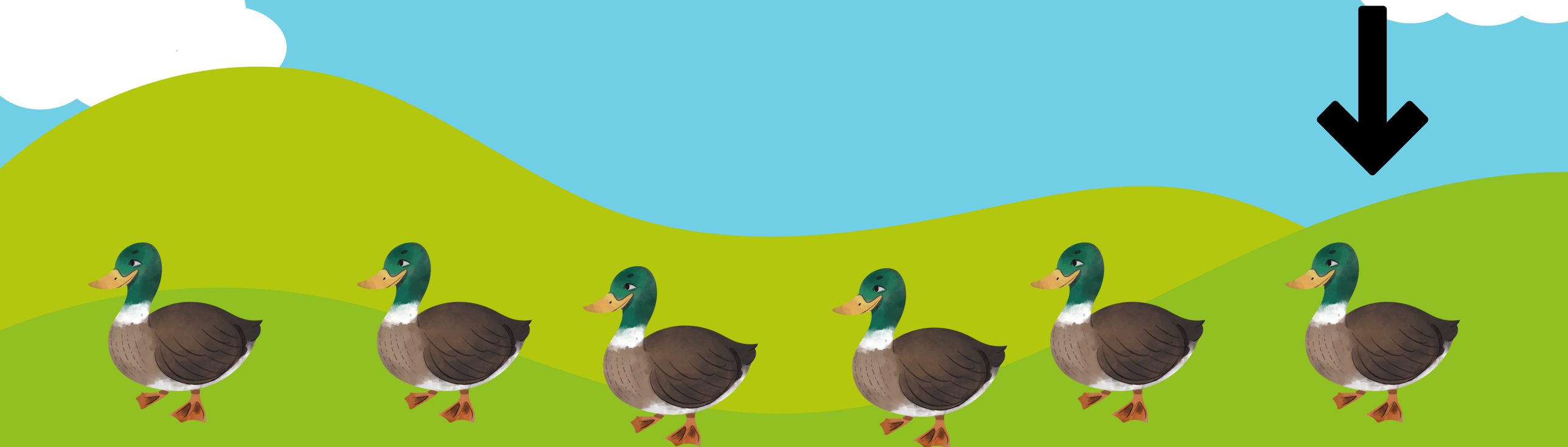

IN QUALE POSIZIONE SI TROVA IL BISONTE?

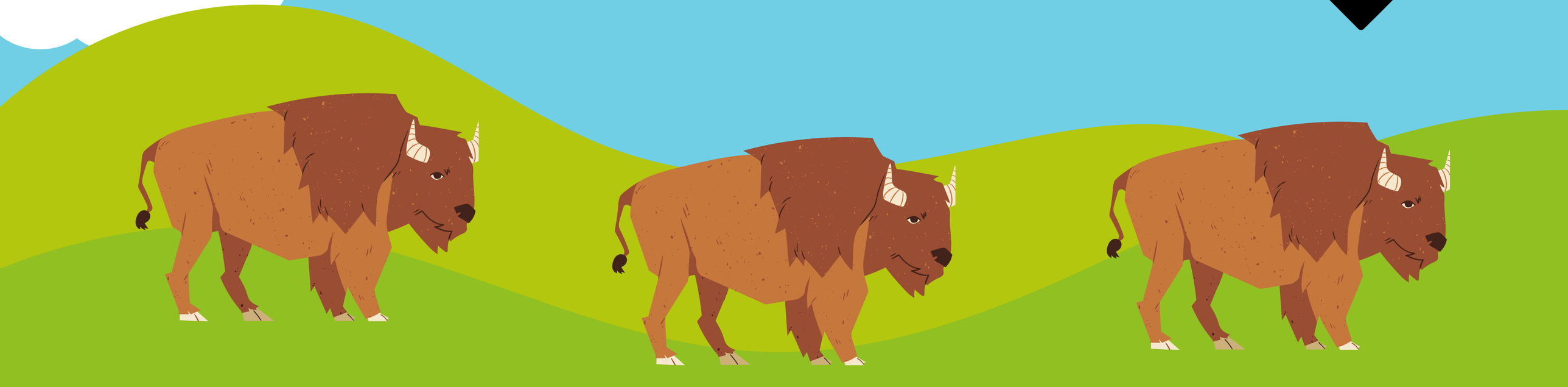

IN QUALE POSIZIONE SI TROVA LA FORMICA?

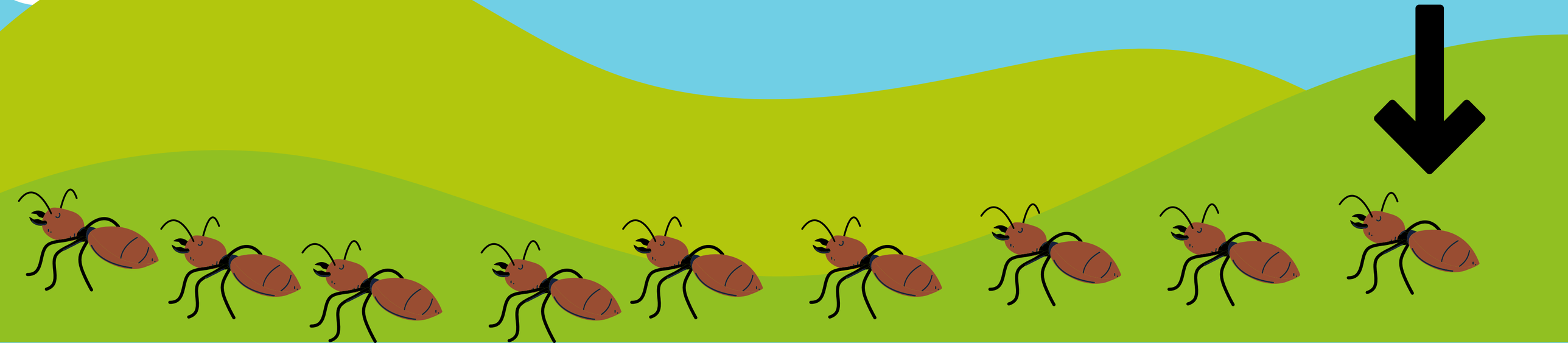

IN QUALE POSIZIONE SI TROVA IL CONIGLIO?

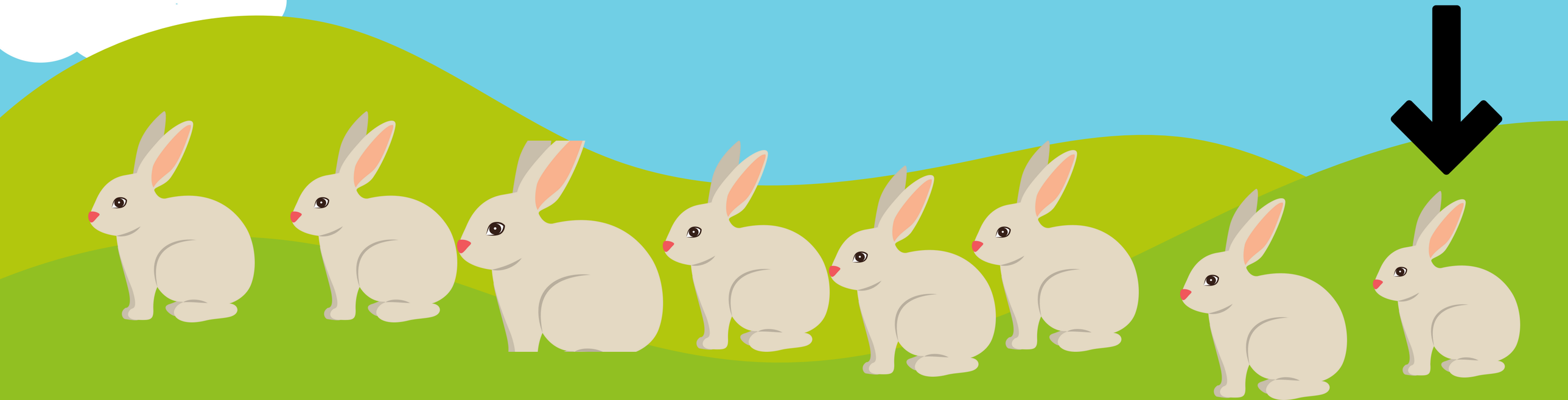

IN QUALE POSIZIONE SI TROVA LA CAPRA?

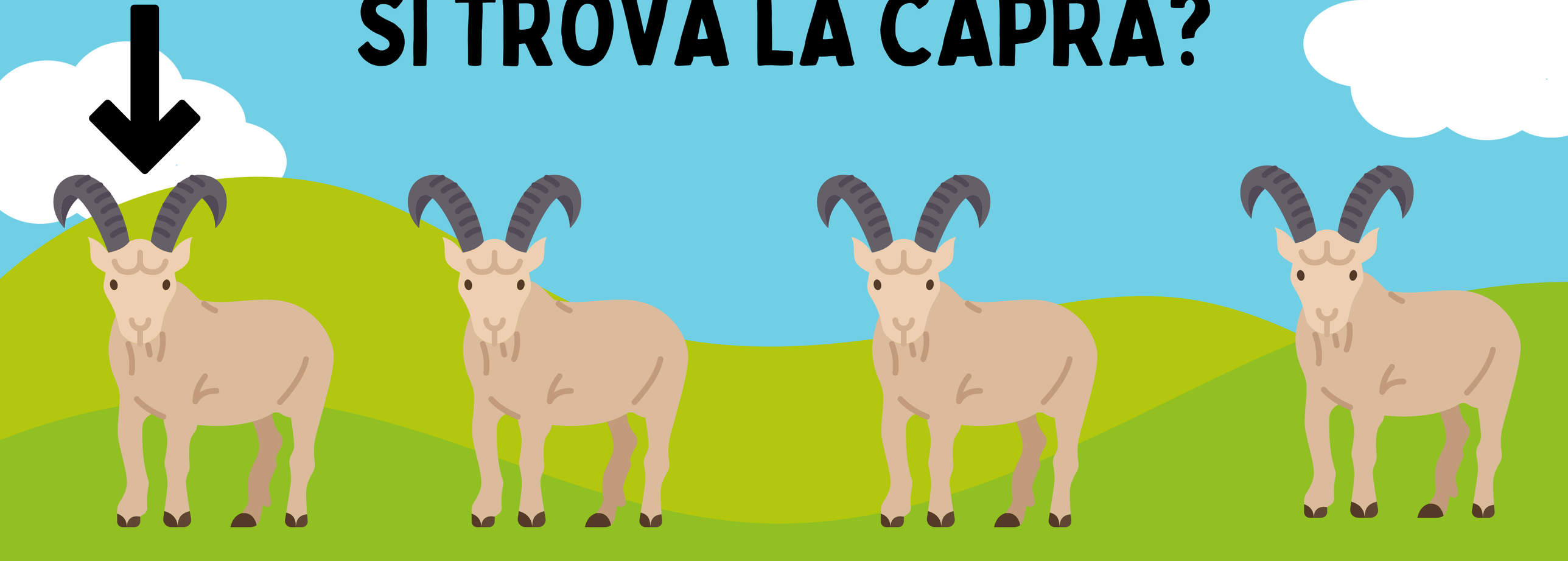

IN QUALE POSIZIONE SI TROVA IL CAVALLO?

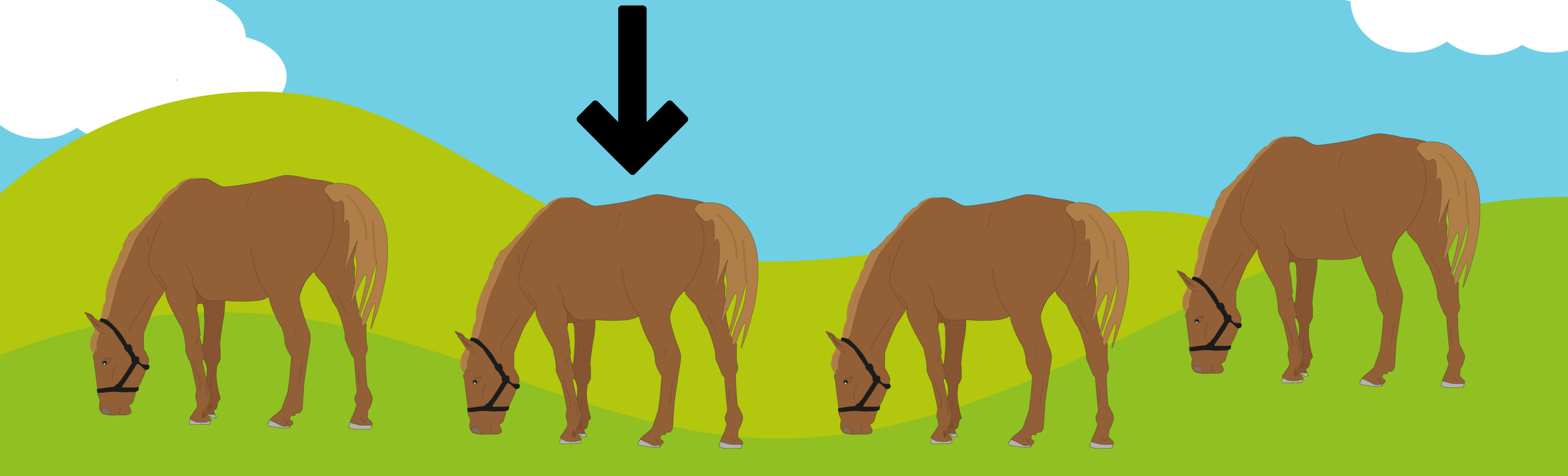

IN QUALE POSIZIONE SI TROVA L`APE?

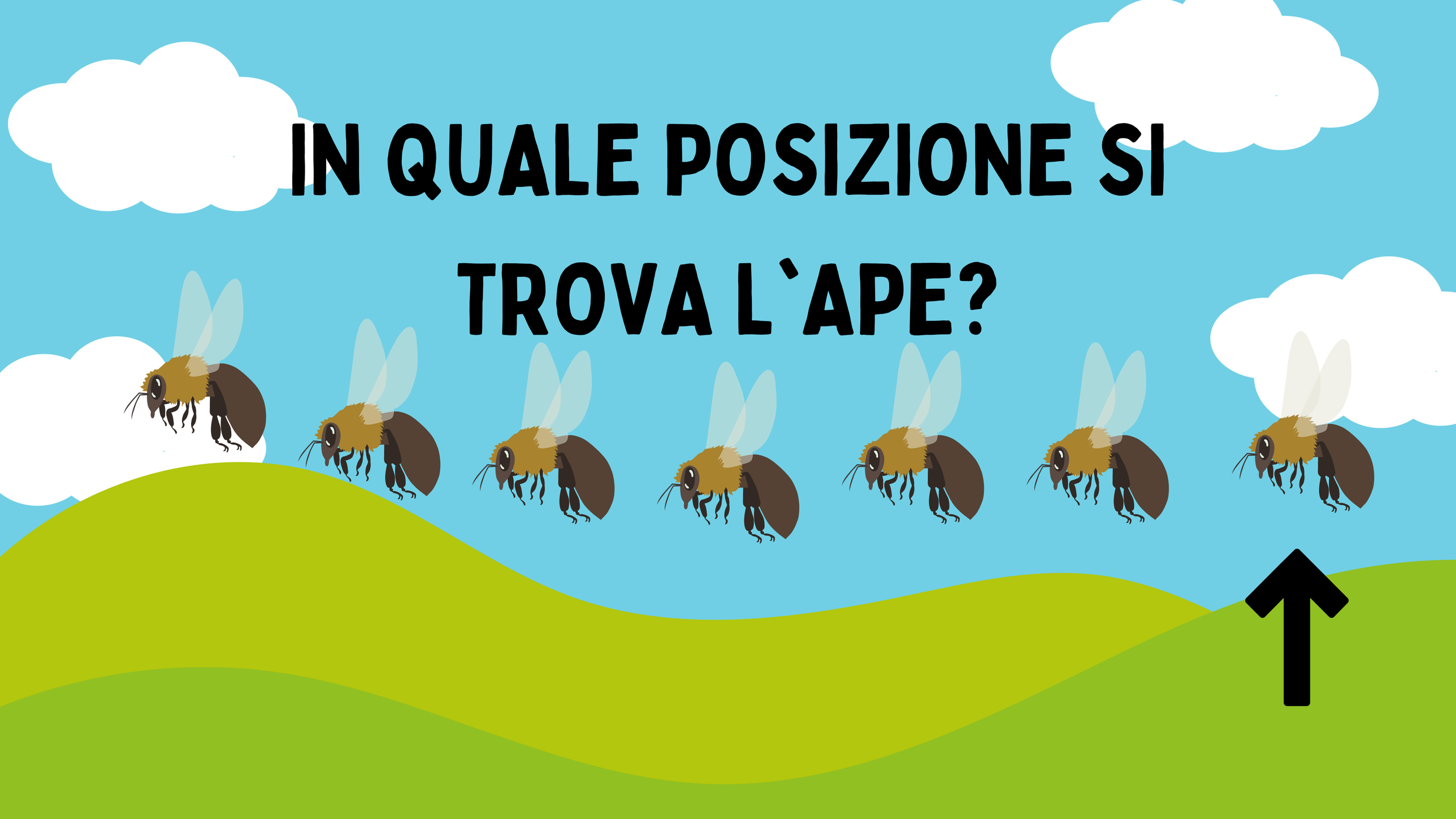

IN QUALE POSIZIONE SI TROVA LA MUCCA?

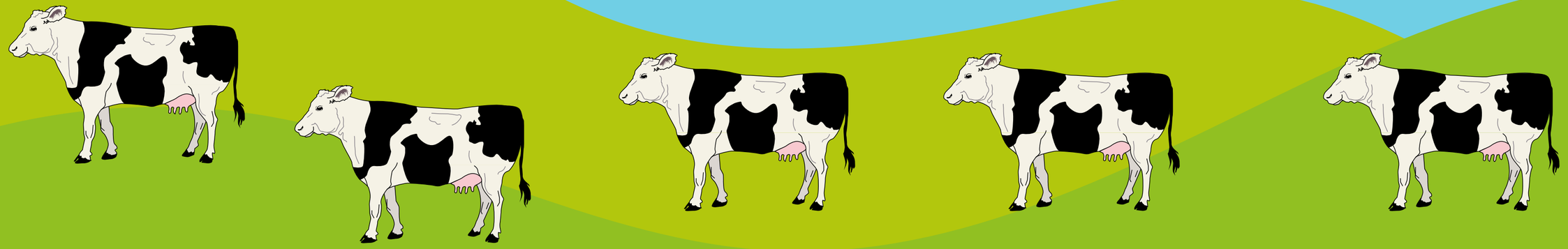